Date: _____

Sunny and Shady

1.

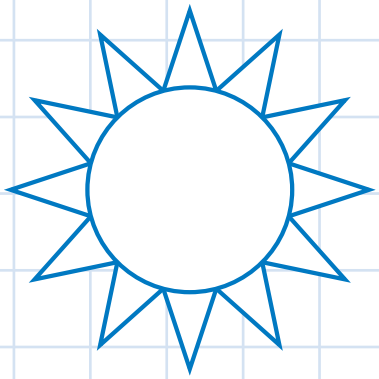

How does the sunny spot feel?

hot warm cool cold

(circle one answer)

2.

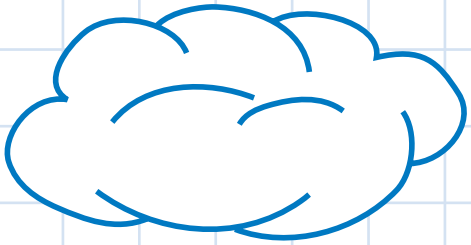

How does the shady spot feel?

hot warm cool cold

(circle one answer)

3.

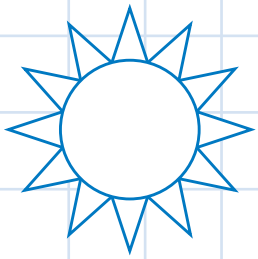

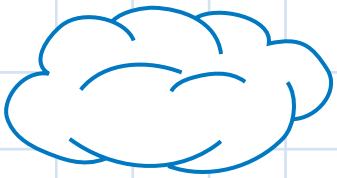

Which spot is brighter?

sunny shady

(circle one answer)

Date: _____

Bags of Ice

Draw how the bags look at the start:

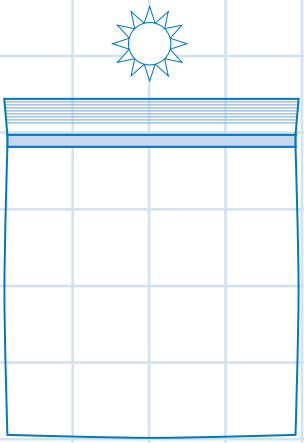

SUNNY

Start

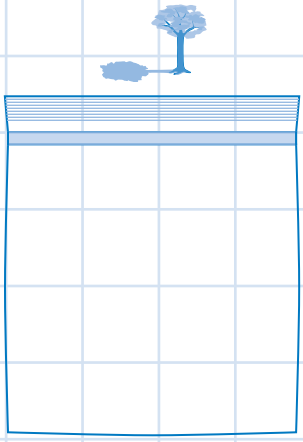

SHADY

Start

Draw how the bags look at the end:

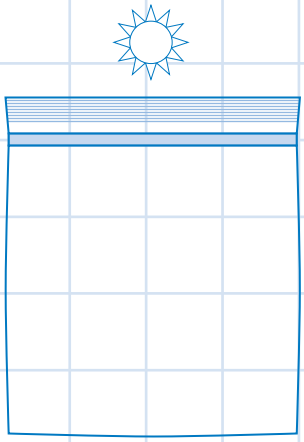

SUNNY

End

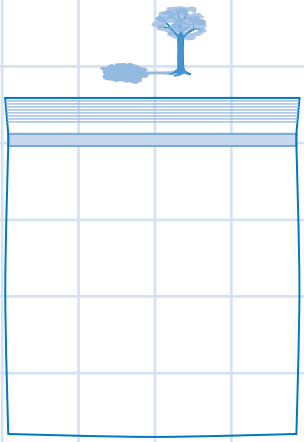

SHADY

End

Think:

Why did the ice melt?

Date: _____

Measuring Temperature

1. Draw the thermometer's red line on the pictures below.

SUNNY

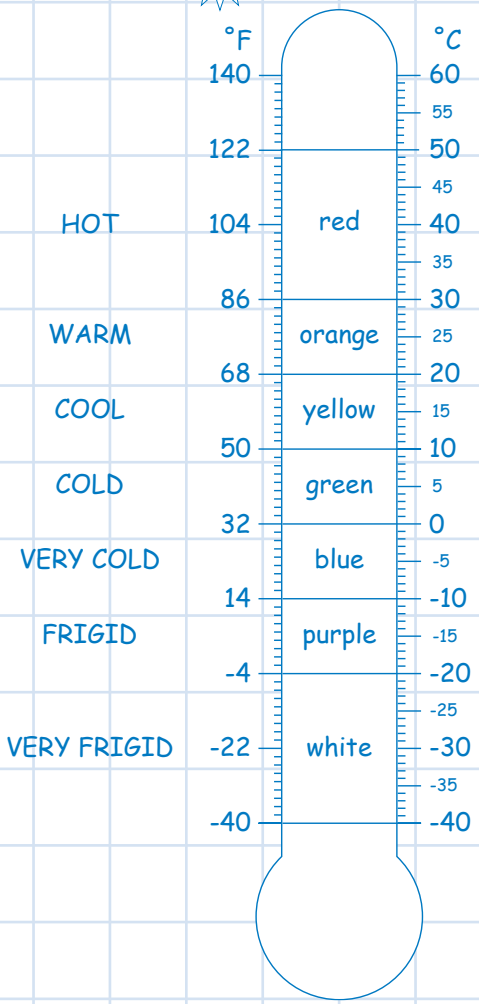

SHADY

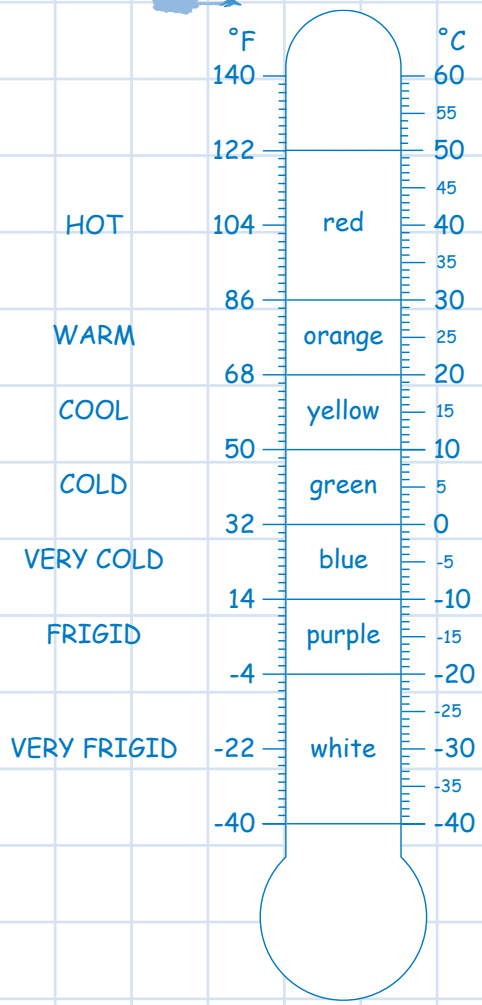

2. temperature = _____ temperature = _____

(color) (color)

3. Which is hotter? sunny shady

(Circle one answer)